INDIAN SCHOOL MUSCAT
PRIMARY SECTION
ANNUAL EXAMINATION- 2019-20
SOCIAL STUDIES

SET A

GRADE III _____ **TOTAL MARKS: 30**

I. Choose the correct answer to fill in the blanks. **(6 x ½ = 3)**

1. The climate of Mumbai is _____.

a. hot and humid	b. moderate	c. extreme

2. The earlier name of Chennai was _____.

a. Madras	b. Madurai	c. Mysore

3. Striking two stones together can make _____.

a. water	b. fire	c. electricity

4. The most popular festival of Mumbai is _____.

a. Pongal	b. Bihu	c. Ganesh Chaturthi

5. The water body which faces Chennai is the _____.

a. Arabian Sea	b. Bay of Bengal	c. Red Sea

6. The first metals discovered by early humans were _____.

a. Copper and Iron	b. Bronze and Mica	c. Iron and Bronze

II. Match the following. **(6 x ½ = 3)**

1.	A famous beach in Mumbai	a.	stone	1. _____
2.	The second longest beach in the world	b.	caves and trees	2. _____
3.	The earliest tools used by humans	c.	Gateway of India	3. _____
4.	An important landmark of Mumbai	d.	Veshti and shirt	4. _____
5.	Traditional dress of men of Chennai	e.	Chaupati	5. _____
6.	Early humans	f.	Marina Beach	6. _____

III. Name the following. **(4 x 1 = 4)**

1. Early humans spent most of their time looking for this thing.

2. Former tennis player born in Chennai.

3. A popular street food of Mumbai

4. An animal that early humans tamed.

IV. Give Reasons. **(2 x 2 = 4)**

Q1. Chennai is a city of temples.

Q2. Different languages are spoken in Mumbai.

V. Answer <u>any three</u> of the following questions. **(3 x 2 = 6)**

Q1. What is Bombay High?

Q2. Name three important industries in Chennai?

Q3. How did early humans kill wild animals?

Q4. Write two sentences about Elephanta Caves.

Q5. What is Kolam?

VI. Distinguish between **(2 x 2 = 4)**

Q1. Public transport and Private transport

Q2. Raft and Sledge

VII. LOOK AT THE PICTURE AND ANSWER THE FOLLOWING QUESTIONS. (4 x 1 = 4)

A.

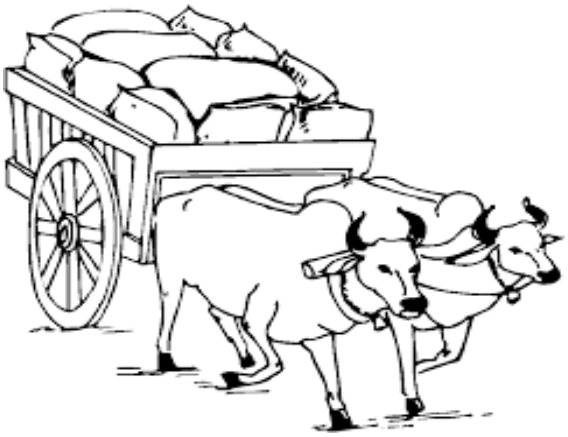

Q1. What is this picture of?

B.

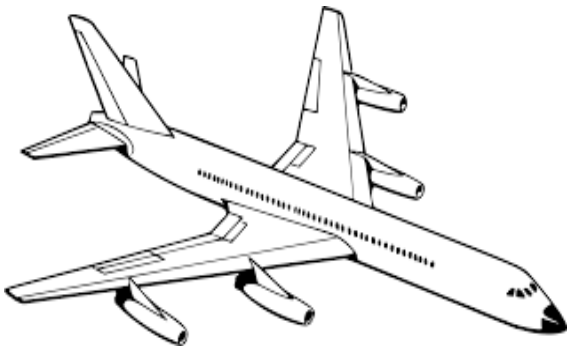

Q1. Do you travel in this kind of aircraft?

Q2. Can you name the official airline of this means of transport of India or Oman?

C.

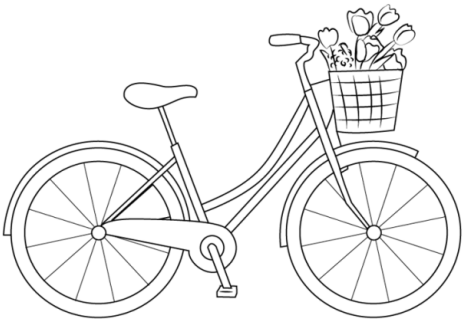

Q1. Name this two-wheeler?

Q2. Can you name another two-wheeler which runs on petrol?

D.

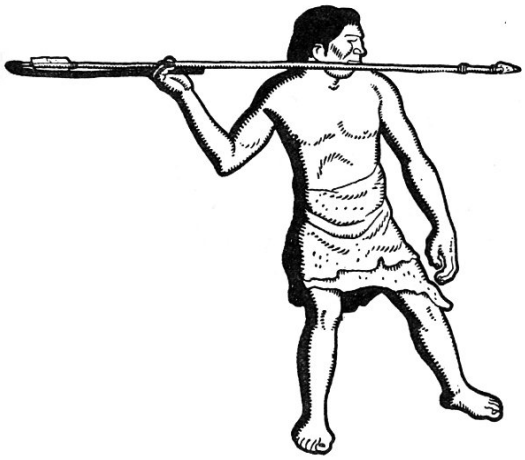

Q1. Identify this person?

VIII. MAP WORK **(2 x 1 = 2)**

Mark the following cities.

A) Mumbai B) Chennai

INDIAN SCHOOL MUSCAT
PRIMARY SECTION
FINAL EXAMINATION
SOCIAL STUDIES

SET B

GRADE III **DATE: 01 / 03 / 2020** **TOTAL MARKS: 30**

I. Choose the correct answer to fill in the blanks. **(6 x ½ = 3)**

1. _____ has one of the best public transport systems.

Chennai	Delhi	Mumbai

2. Early humans spent most of their time looking for _____.

shelter	food	water

3. The _____ is a famous landmark of Chennai.

Kapaleeshwar Temple	Snake Park	Fort St. George

4. The climate of Mumbai is _____.

humid	moderate	hot

5. Chennai is the _____ largest city in India.

second	seventh	fourth

6. Early humans made _____ using sticks and sharp stones.

tools	homes	clothes

II. Match the following. **(6 x ½ = 3)**

1	animal skins were used as	a	Carnatic	1 -
2	traditional dress of women	b	Suburban	2 -
3	popular sweet dish	c	Sledge	3 -
4	Traditional music	d	Srikhand	4 -
5	local trains	e	Saree and blouse	5 -
6	cart without wheels	f	Clothes	6 -

III. Name the following. **(4 x 1 = 4)**

1. A tool usually drawn by animals or to turn the soil. _____
2. Famous chess player. _____
3. Logs tied together. _____
4. Cave with rock cut temples. _____

IV. Give Reasons. **(2 x 2 = 4)**

1. Marine Drive is also known as the Queen's necklace.
2. Rice is the staple food of the people of Chennai.

V. Answer the following questions. (<u>ANY 3</u>) **(3 x 2 = 6)**

1. Describe the climate of Mumbai.
2. What is Kolam?
3. How did early humans discover farming?
4. What is Bombay High?
5. Why did early humans settle near rivers?

VI. Differentiate between **(2 x 2 = 4)**

1. Raft and Sledge
2. Private transport and Public Transport.

VII. Identify the following. **(4 x 1= 4)**

a.

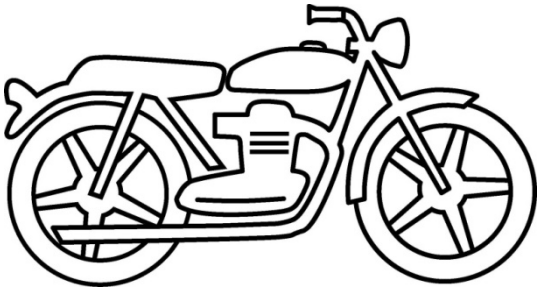

b.

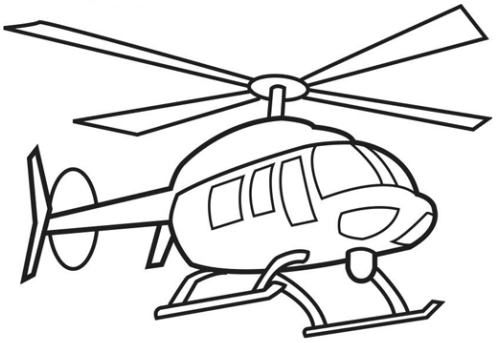

c.

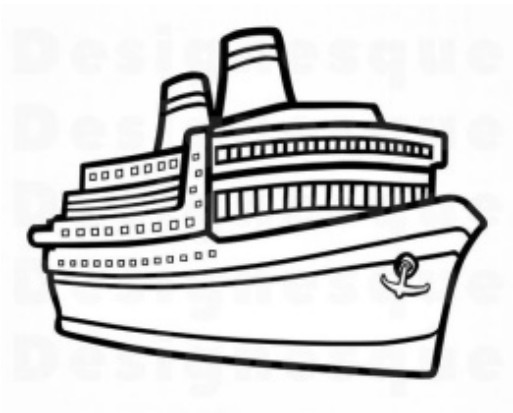

d.

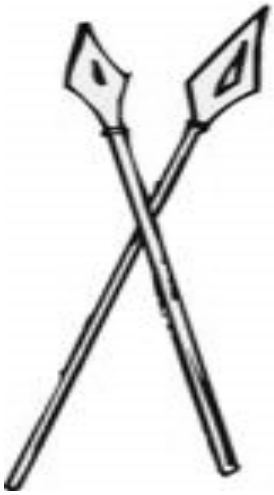

f.

VIII. MAP WORK **(2 x 1 = 2)**

Q1. Mark the following cities on the given map of India.

a. Mumbai

b. Chennai

INDIAN SCHOOL MUSCAT
PRIMARY SECTION
ANNUAL EXAMINATION- 2019-20
SOCIAL STUDIES

SET D

GRADE III_____ **TOTAL MARKS: 30**

I. Choose the correct answer to fill in the blanks. **(6 x ½ = 3)**

1. Bombay High is a/an_____.

a. high mountain	b. important oilfield	c. college in Mumbai

2. A place along the coast where ships load and unload goods is called a/an _____.

a. airport	b. port	c. factory

3. The old name for Chennai was _____.

a. Madurai	b. Madras	c. Mahabalipuram

4. The harvest festival of Chennai is called _____.

a. Pongal	b. Holi	c. Bihu

5. The earliest tools used by humans were made of _____.

a. stone	b. iron	c. steel

6. Carts without wheels that can be pulled along the ground are called _____.

a. rafts	b. sledges	c. ploughs

II. Match the following. **(6 x ½ = 3)**

1.	Juhu	a.	language	1. _____
2.	Marathi	b.	beach	2. _____
3.	Bharatanatyam	c.	chess	3. _____
4.	Vishwanathan Anand	d.	dance	4. _____
5.	Sledge	e.	metal	5. _____
6.	Iron	f.	cart without wheels	6. _____

III. Name the following. **(4 x 1 = 4)**

1. Former tennis player born in Chennai._____.

2. The old name for Mumbai was _____.

3. Early humans lived in _____.

4. Rubbing two stones together can make _____.

IV. Give Reasons. **(2 x 2 = 4)**

Q1. Marine Drive is also called the Queen's Necklace.

Q2. Rice is the staple food of the people in Chennai.

V. Answer <u>any three</u> questions. **(3 x 2 = 6)**

Q1. Write two sentences about Elephanta Caves.

Q2. What is Bombay High?

Q3. Name the important industries in Chennai.

Q4. How did early humans kill wild animals?

Q5. Describe the climate of Chennai.

VI. Distinguish between **(2 x 2 = 4)**

Q1. Private and Public Transport.

Q2. Sledge and Raft.

VII. IDENTIFY THE PICTURE. **(4 x 1 = 4)**

a. 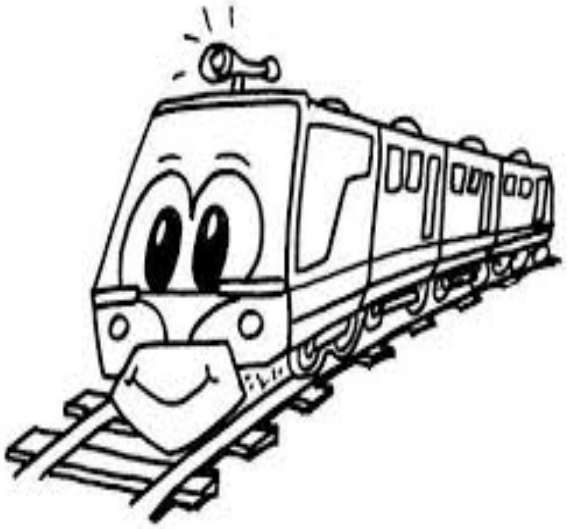	**b.** 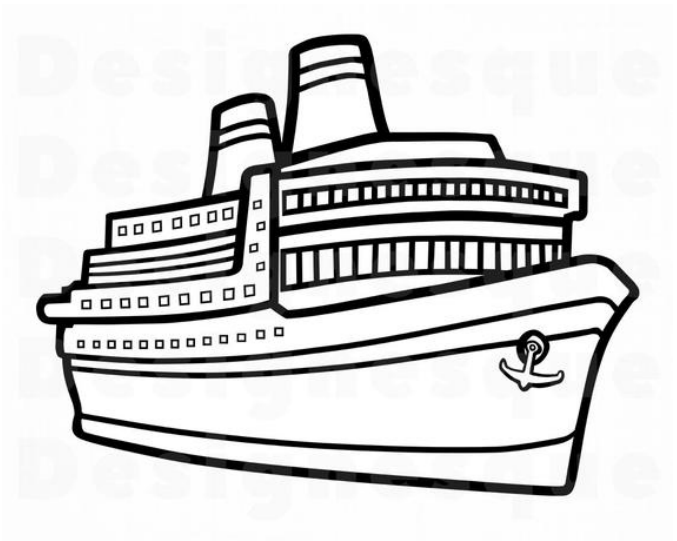
c. 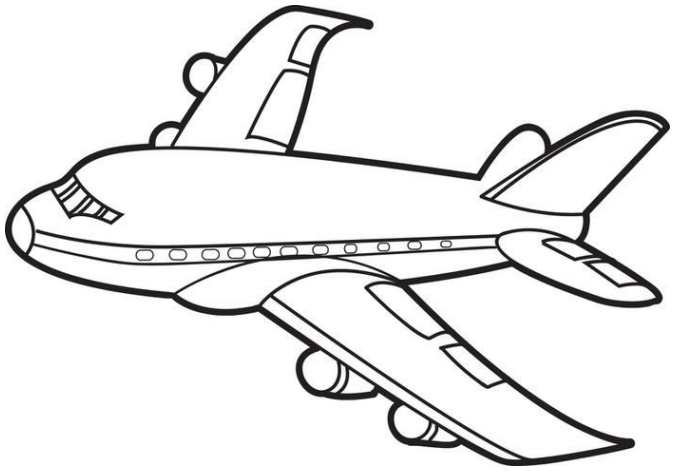	**d.** 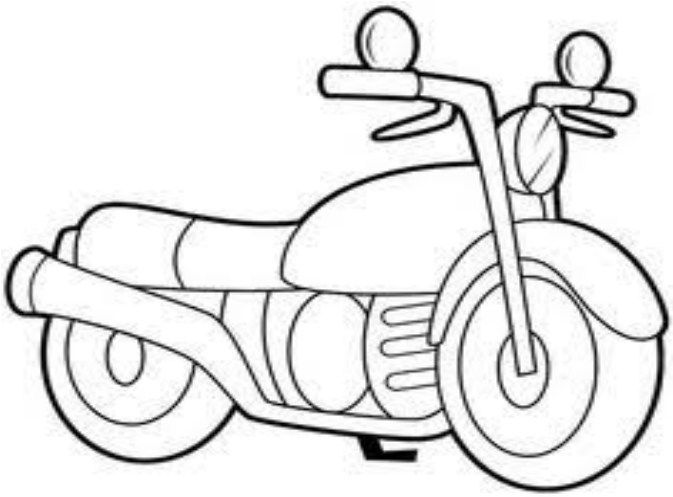

VIII. MAP WORK **(2 x 1 = 2)**

Q1. Mark the following cities.

a. Mumbai

b. Chennai

INDIAN SCHOOL MUSCAT
PRIMARY SECTION
ANNUAL EXAMINATION- 2019-20
SOCIAL STUDIES

SET C

GRADE III_____ **TOTAL MARKS: 30**

I. Choose the correct answer to fill in the blanks. **(6 x ½ = 3)**

1. The most popular festival of Mumbai is _____.

Ganesh Chaturthi	**Diwali**	**Pongal**

2. The invention of_____is considered to be a landmark in the history of mankind.

sledge	**wheel**	**house**

3. The popular sweet dish of Chennai is _____.

Rasam	**Rice**	**Kesari**

4. A place along the coast where the ships load and unload is called a _____.

port	**factory**	**airport**

5. The earlier name of Chennai was _____.

Madurai	**Mahabalipuram**	**Madras**

6. Striking two stones together can make _____.

electricity	**fire**	**water**

II. Match the following. **(6 x ½ = 3)**

1.	Traditional music of Chennai	a.	Bollywood	1. _____
2.	straight logs tied together	b.	Marina Beach	2. _____
3.	tools of early humans	c.	Gateway of India	3. _____
4.	thriving film industry of Mumbai	d.	raft	4. _____
5.	longest beach of Chennai	e.	Carnatic	5. _____
6.	An important landmark of Mumbai	f.	animal horns and bones	6. _____

III. Name the following. **(4 x 1 = 4)**

1. The first metals discovered by early humans.
2. A popular street food of Mumbai.
3. I am the language mostly spoken in Chennai.
4. A cart without wheel that can be pulled and pushed along the ground.

IV. Give Reasons. **(2 x 2 = 4)**

Q1. Marine Drive is called Queen's Necklace.

Q2. Rice is the staple food of the people in Chennai.

V. Answer <u>any 3</u> of the following questions. **(3 x 2 = 6)**

Q1. What is Bombay High?

Q2. What is Kolam?

Q3. How did early humans discover farming?

Q4. Describe the climate of Chennai.

Q5. How did early humans kill wild animals?

VI. Distinguish between **(2 x 2 = 4)**

Q1. Raft and Sledge

Q2. Public Transport and Private Transport

VII. A. Identify the Picture **(4 x 1 = 4)**

i) **ii)** **iii)**

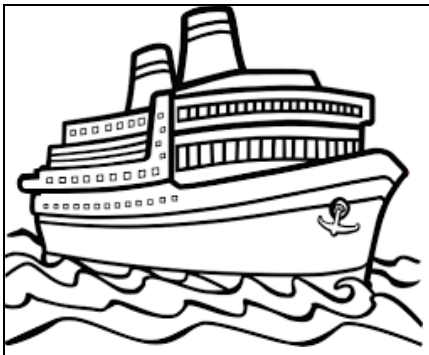	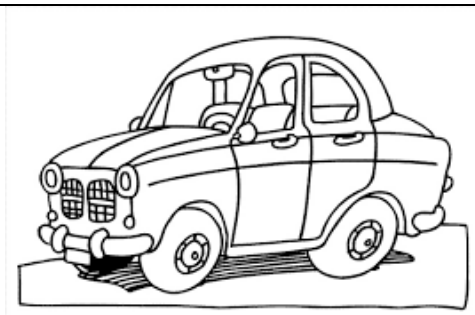	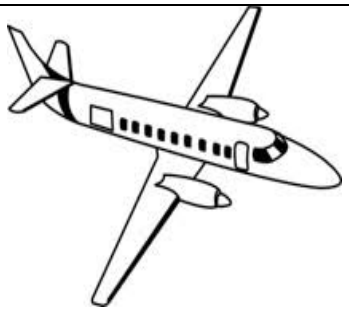

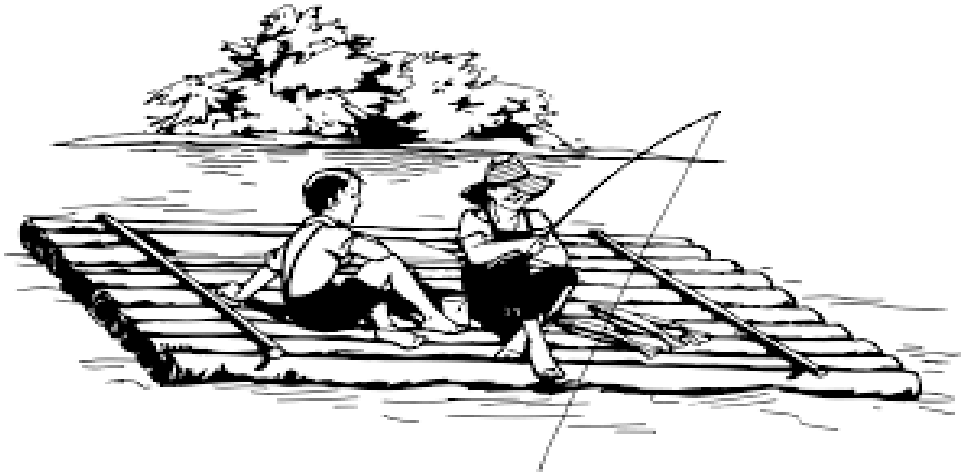

B. Look at the picture.

This was discovered before the invention of the wheel.

_____

VIII. Mark Mumbai and Chennai in the given map of India. **(2 x 1 = 2)**